## What numbers do you see in each of the images below?

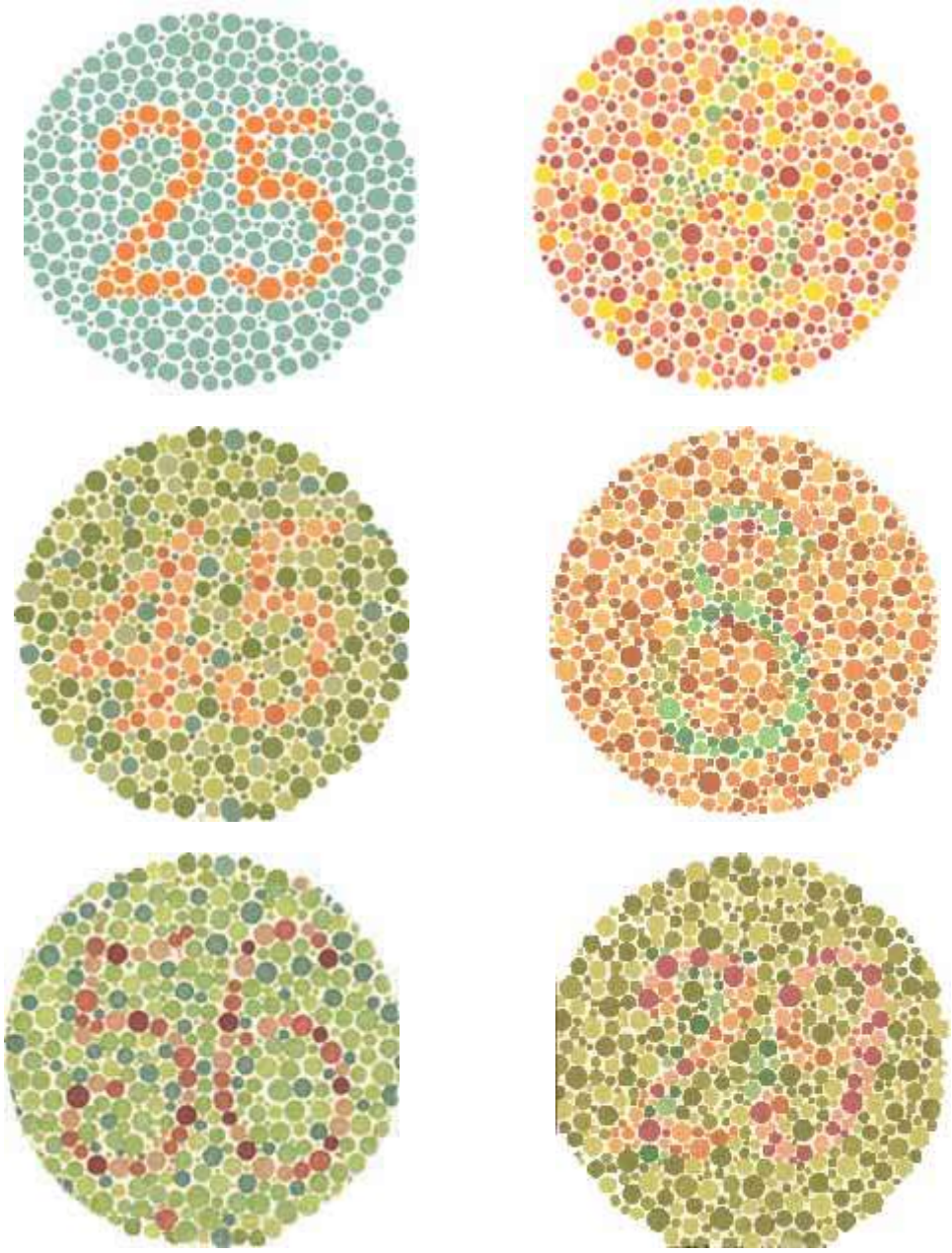

*See below for answers

*Answers: Top-left=25, Top-right=6, Middle-left=45, Middle-right=8, Bottom-left=56, Bottom-right=29